Term 1

Reasoning Trainer

Score

Chapters: 1, 2 and 3

Class: 3

Maximum Marks: 25
Time: 35 Min.

1. Which is the odd one out? [ ]

(A) 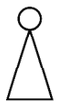 (B) 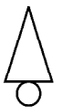 (C) 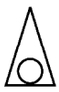 (D) 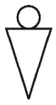

2.

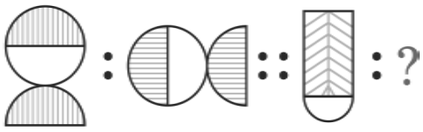

Find the matching pair. [ ]

(A) 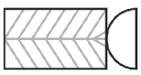 (B) 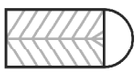 (C) 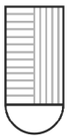 (D) 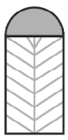

3. Which is different from the others ? [ ]

(A) 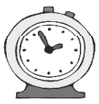 (B) 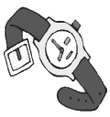 (C) 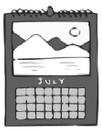 (D) 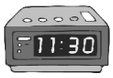

4.

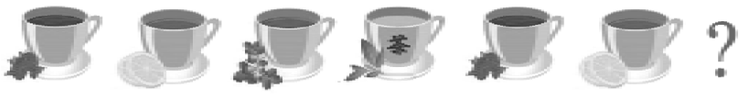

Which one comes next ? [ ]

(A) 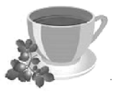 (B) 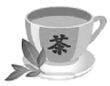 (C) 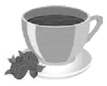 (D) 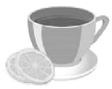

5. Which is different from the others ? [ ]

(A) 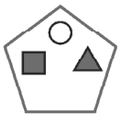 (B) 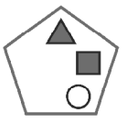 (C) 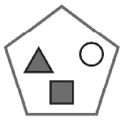 (D) 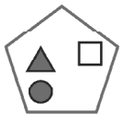

6.

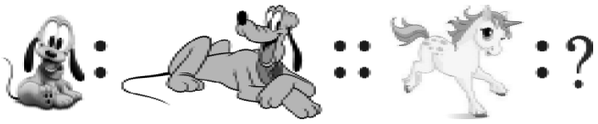

Which figure below completes the second pair in the same way as the first pair? [ ]

(A) 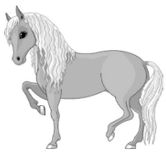 (B) 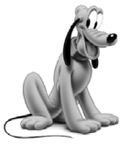 (C) 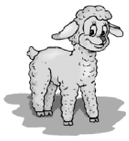 (D) 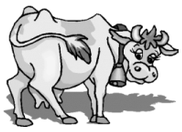

7.

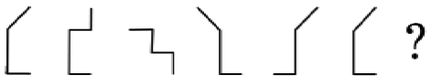

Which one comes next ? [ ]

(A) 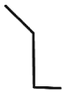 (B) 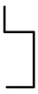 (C) 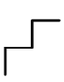 (D) 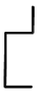

8.

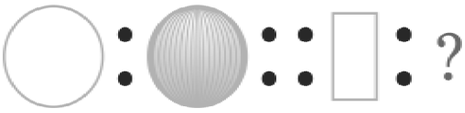

Which pattern below completes the second pair in the same way as the first pair? [ ]

(A) 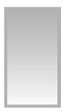 (B) 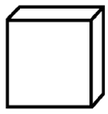 (C) 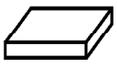 (D) 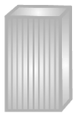

9. Find the odd one out. [ ]

(A) 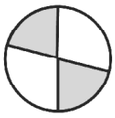 (B) 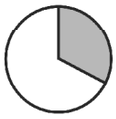 (C) 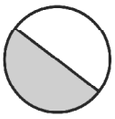 (D) 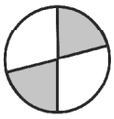

10.

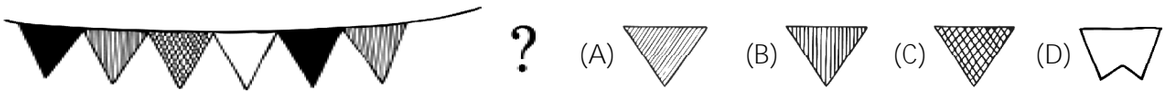

Which one comes next ? [ ]

11.

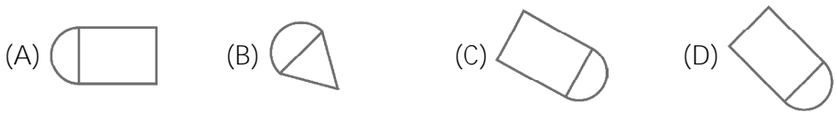

Find the odd one out. [ ]

12.

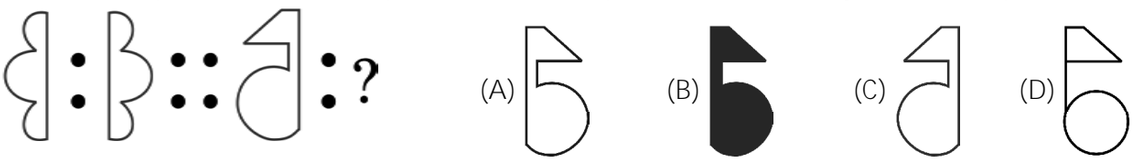

Which pattern below completes the second pair in the same way as the first pair? [ ]

13.

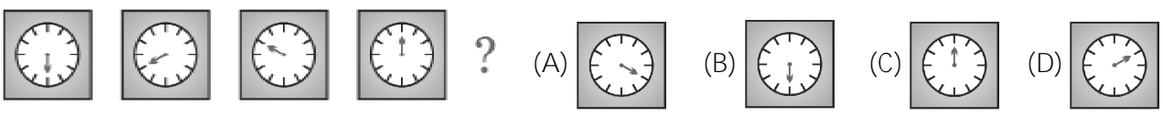

What comes next ? [ ]

14.

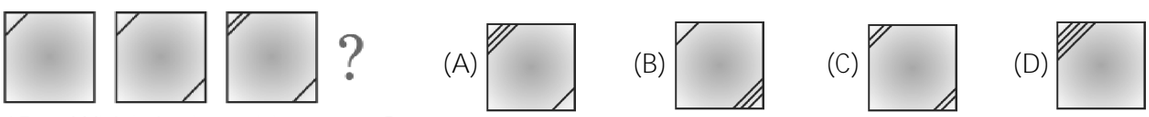

Which one comes next ? [ ]

15.

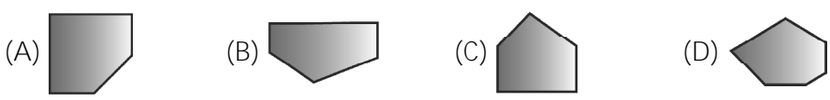

Which is the odd one out? [ ]

16.

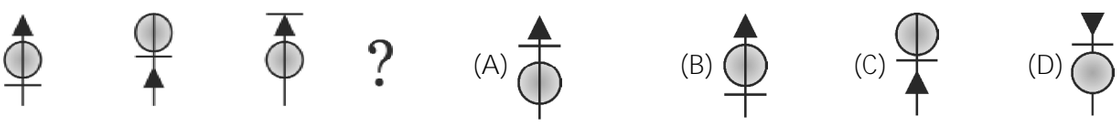

Which one comes next ? [ ]

17.

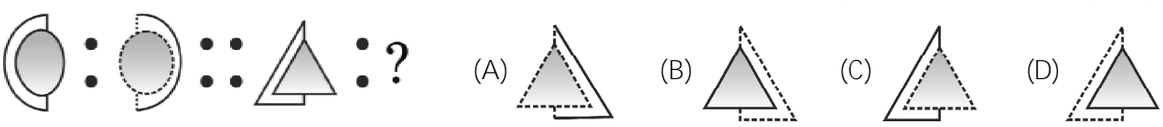

Which pattern below completes the second pair in the same way as the first pair? [ ]

18.

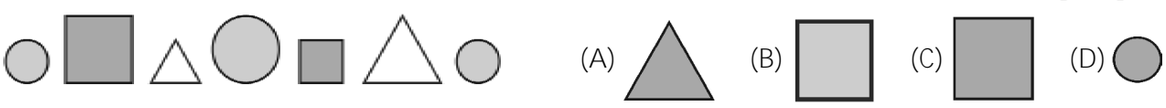

Which one comes next ? [ ]

19.

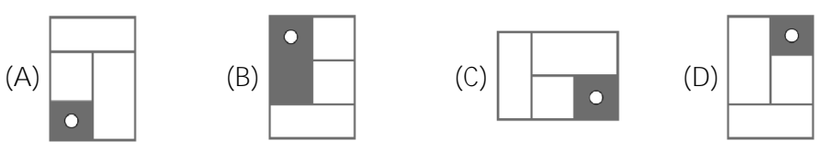

Find the odd one out. [ ]

20.

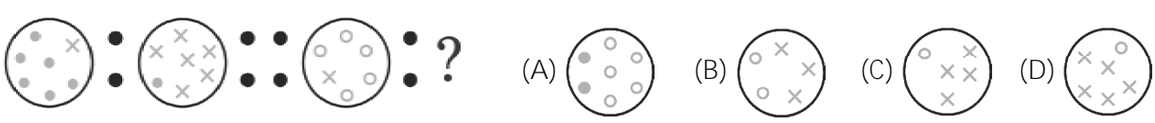

Which pattern below completes the second pair in the same way as the first pair? [ ]

21.

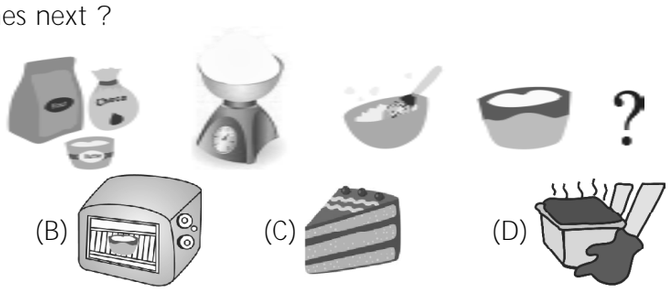

Which one comes next ? [ ]

22. Which is the odd one out? [ ]

(A) 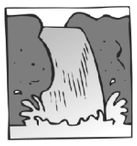 (B) 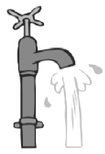 (C) 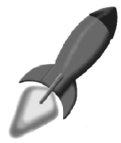 (D) 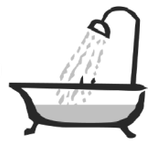

23.

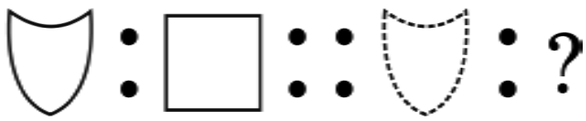

Which pattern below completes the second pair in the same way as the first pair? [ ]

(A) 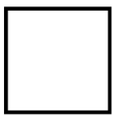 (B) 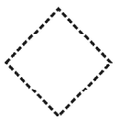 (C) 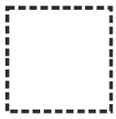 (D) 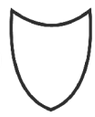

24.

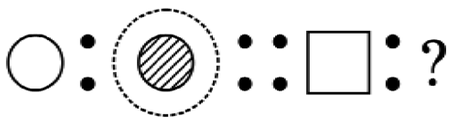

Which pattern below completes the second pair in the same way as the first pair? [ ]

(A) 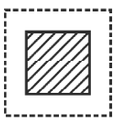 (B) 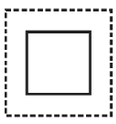 (C) 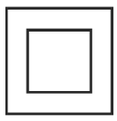 (D) 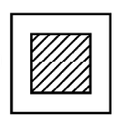

25. Find the odd one out. [ ]

(A) 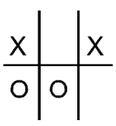

(B) 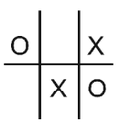

(C) 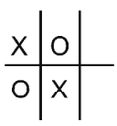

(D) 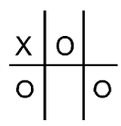